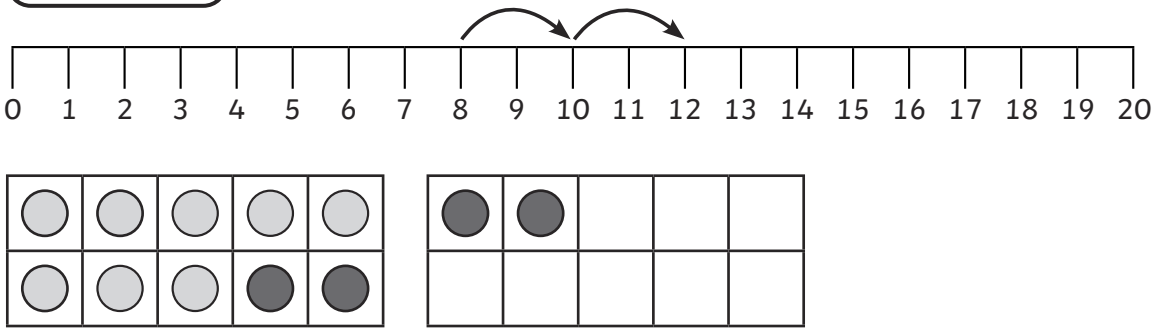

8 + 4

0 1 2 3 4 5 6 7 8 9 10 11 12 13 14 15 16 17 18 19 20

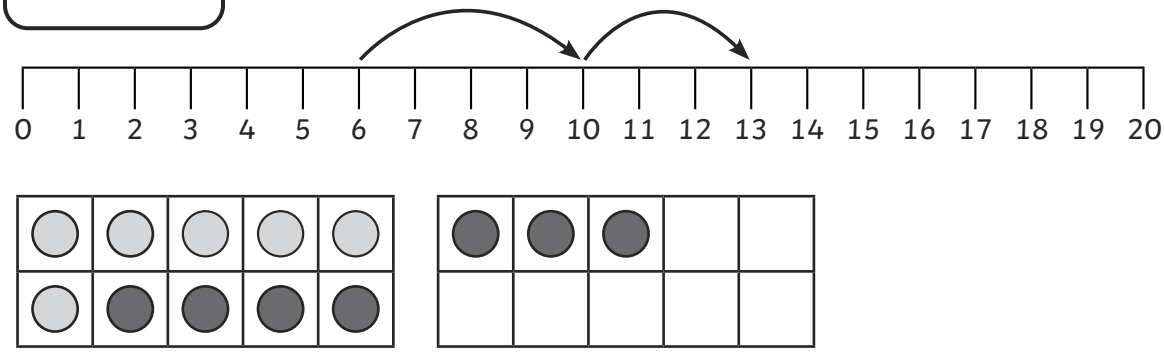

6 + 7

0 1 2 3 4 5 6 7 8 9 10 11 12 13 14 15 16 17 18 19 20

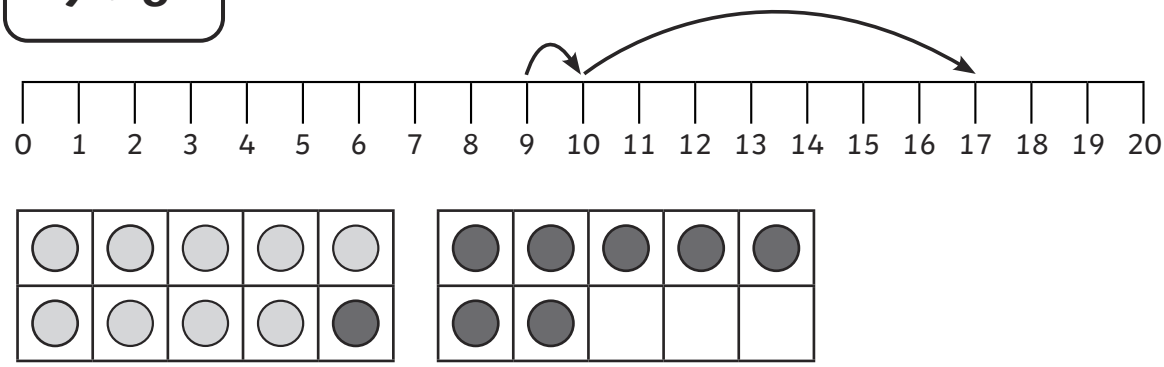

9 + 8

0 1 2 3 4 5 6 7 8 9 10 11 12 13 14 15 16 17 18 19 20

5 + 9

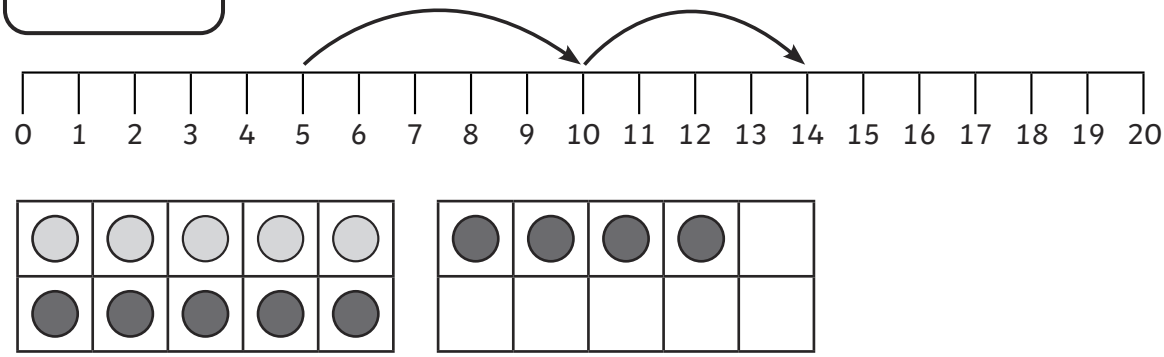
0 1 2 3 4 5 6 7 8 9 10 11 12 13 14 15 16 17 18 19 20

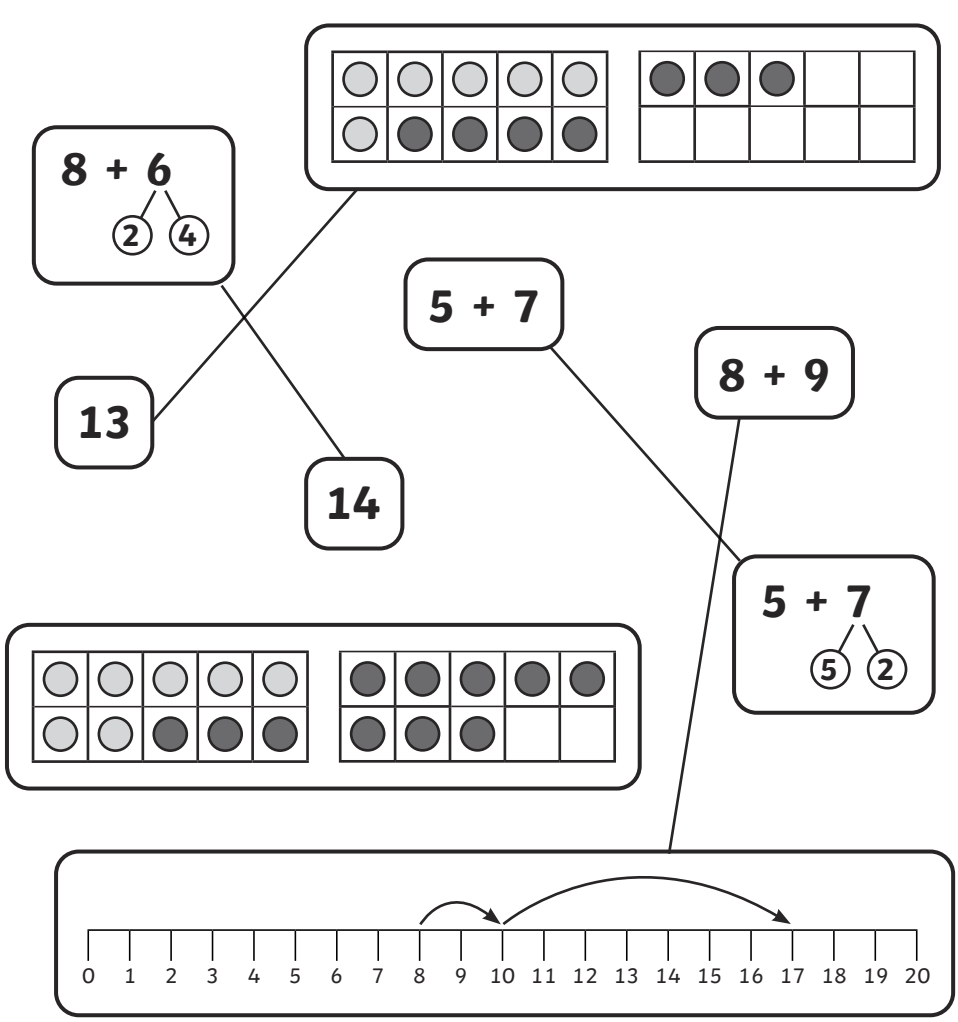

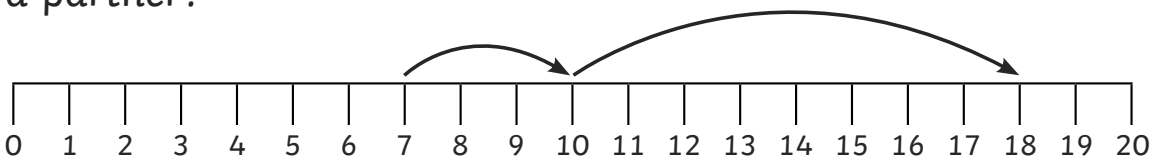

Can you draw a number line or part-whole model to match the one without a partner?

7 + 11

3 8

Tick the ways that use making 10 to help him work out how many stickers he has.

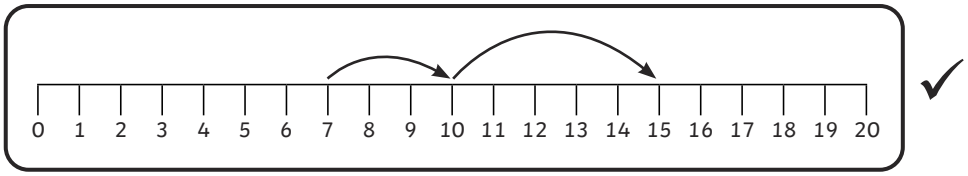

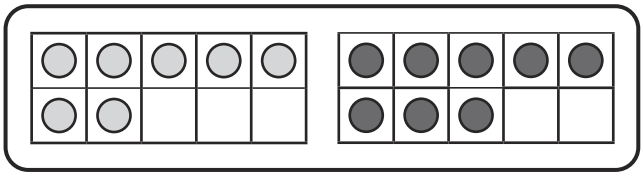

7 + 8
3 5

7 + 8
2 6

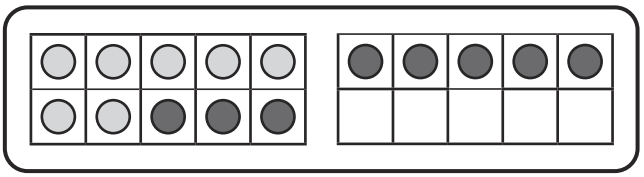

Children's word problems should be solved by carrying out the calculation 8 + 5.